Evaluate the Composition of Functions with Graphs **Name_____**

Target 1: I understand how to evaluate composite functions using a graph.

1.

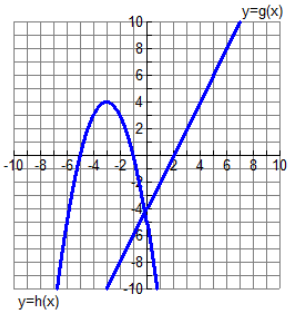

The graphs of $y = g(x)$ and $y = h(x)$ are shown in the graph below. Approximate the value of $g\left(\mathrm{h}(-4)\right)$.

Target 2: I understand how to sketch graphs of composite functions.

1.

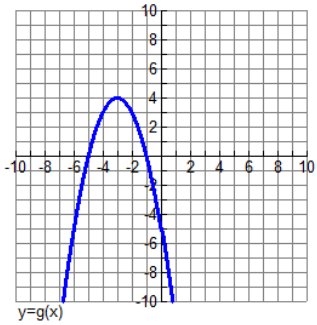

The graph of $y = g(x)$ is how in the graph below. Sketch the graph of $y = g(x-5)-4$ on the same grid.

Target 3: I understand the meaning of function expressions as related to the graph.

1.

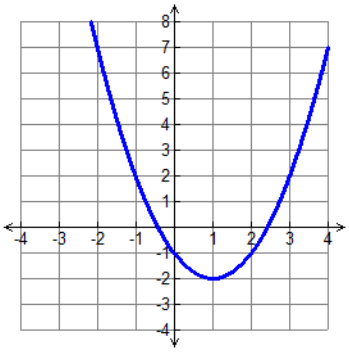

Find $f(3)$ and $f(2)$. Illustrate the meaning of $f(3)-f(2)$ on the graph below.

2.

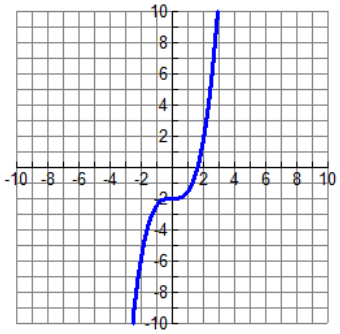

Illustrate the meaning of $\dfrac{f(2)-f(0)}{2-0}$ on the graph below.